Name_____ **Angles**

Protractor- A protractor is used to measure angles.

Directions: Use your protractor to measure each angle. Write the angle measurement. Determine and write whether the angle is *Right*, *Acute*, or *Obtuse*.

1.

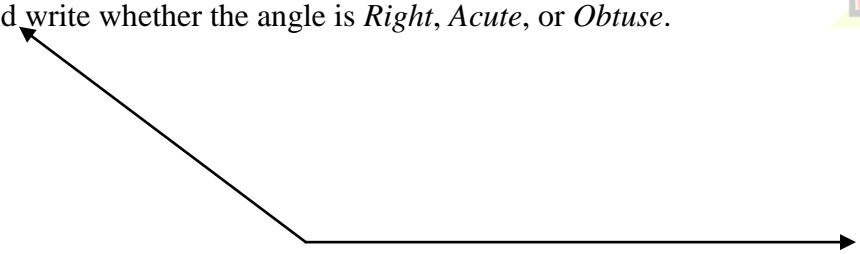

Measure_____ Angle type_____

2.

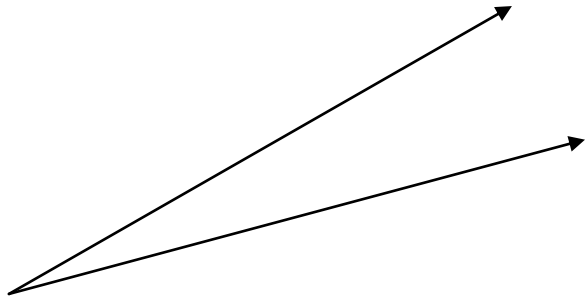

Measure_____ Angle type_____

3.

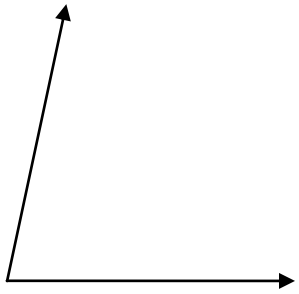

Measure_____ Angle type_____

4.

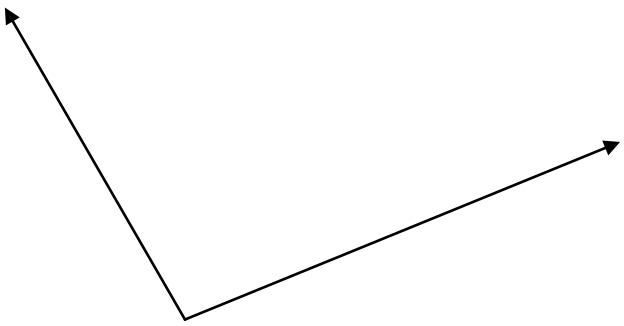

Measure_____ Angle type_____

5.

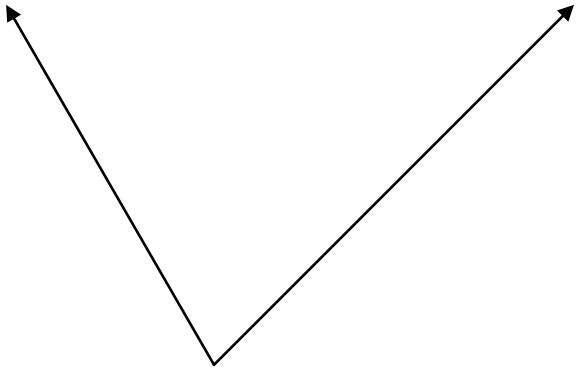

Measure_____ Angle type_____

6.

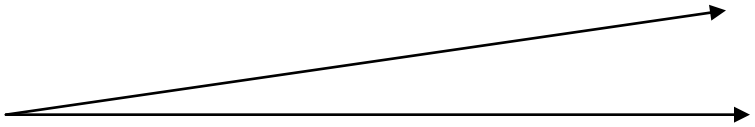

Measure_____ Angle type_____

7.

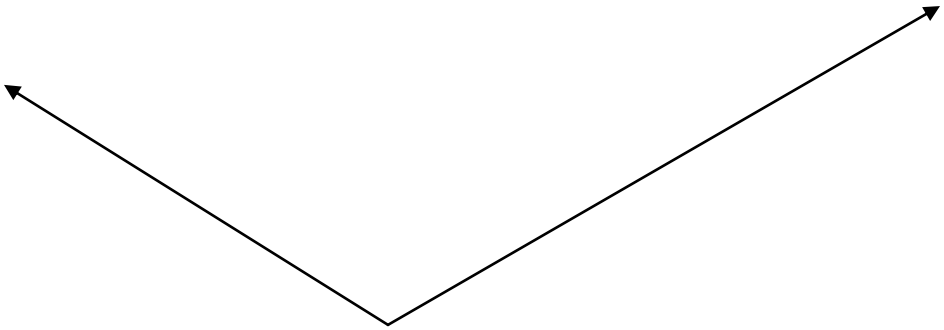

Measure_____ Angle type_____

8.

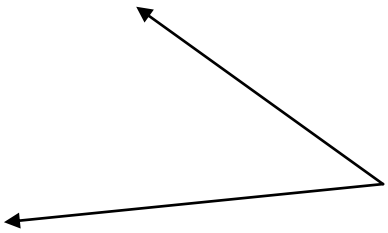

Measure_____ Angle type_____